Preview File Edit View Go Tools Window Help 100% Mon 10:54 AM Jennifer Whalen
CanYouMakeChangeTaskCardsforMoneyMathSkills.pdf (page 6 of 20)

Can You Make CHANGE? #9

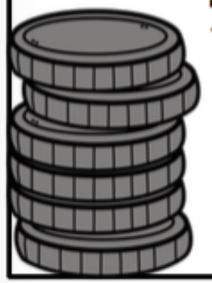

Savannah and her mom went grocery shopping. If their groceries cost $70.95 and they paid with a one hundred dollar bill, how much change will they get back?

Can You Make CHANGE? #10

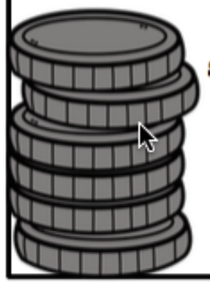

Alex bought a skateboard for $46.80. If he paid with a fifty dollar bill, how much change should he receive?

Can You Make CHANGE? #13

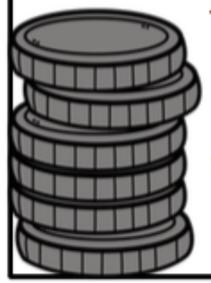

Ivy went to the pet store to buy food for her dog. The food cost $21.24. If she gave the cashier forty dollars, how much change should she get back?

Can You Make CHANGE? #14

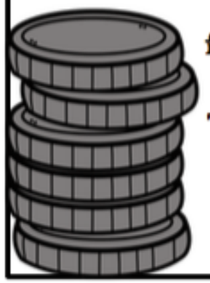

Theo bought a present for his best friend. If the present cost $18.08 and Theo paid with a twenty dollar bill, how much change should he receive?

Can You Make CHANGE? #11

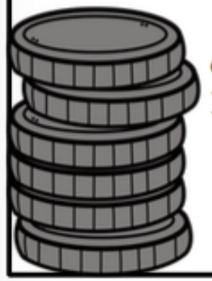

Leah bought a pair of earrings that cost $15.41. If she gave the cashier a twenty dollar bill, how much change will she get back?

Can You Make CHANGE? #12

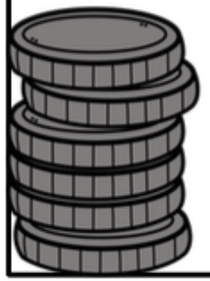

Devin went to the museum. If the admission cost was $11.10 and he have the cashier a twenty dollar bill, how much change should he receive?

Can You Make CHANGE? #15

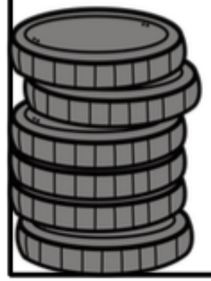

Aubrey went to the county fair and bought some cotton candy as a treat. The cotton candy cost $4.50. If Aubrey paid with a five dollar bill, how much change should she get back?

Can You Make CHANGE? #16

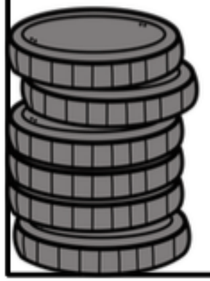

Mrs. Nelson bought a cup of coffee. She gave the cashier a ten dollar bill, but the coffee only cost $2.28. How much change should she receive?

© Love to Learn, 2017

© Love to Learn, 2017